Fossil Illustration	Plant or Animal Name	Plant or Animal Group	Eon	Era	Period
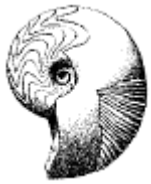					
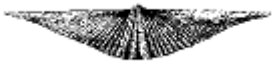					
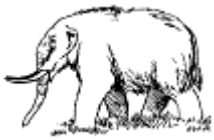					
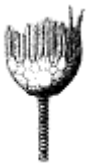					
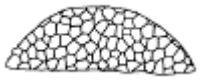					
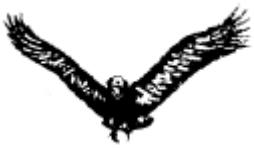					

Assignment is © L. Immoor geolor, geoteach 2005
Unless otherwise stated...Credit for illustrations:
The University Of the State of New York; Board of Regents;

NAME: _____ DATE: _____

CLASS: _____ TEACHER: _____

Student Worksheet: Fossil Identification

Often knowledge is acquired by looking in more than one place! This exercise will require you to consult a reference chart, look at several areas of the chart, then fill in answers with pertinent information for several fossils pictured on this page.

In order to complete this worksheet, be sure to consult this Geologic Time Reference Table. Look at each illustration and provide the correct:
Name of the Plant or Animal, Fossil Category (Example: Bird, Trilobite, etc.) as well as the Eon, Era and Period in which the animal or plant lived.

Fossil Illustration	Plant or Animal Name	Plant or Animal Group	Eon	Era	Period
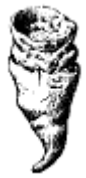					
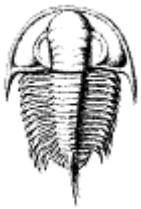					
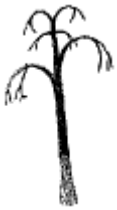					
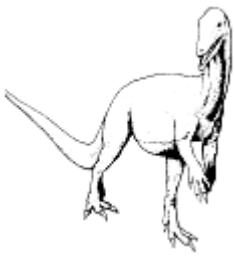					

Continue to Page 2

GEOLOGIC HISTORY OF NEW YORK STATE

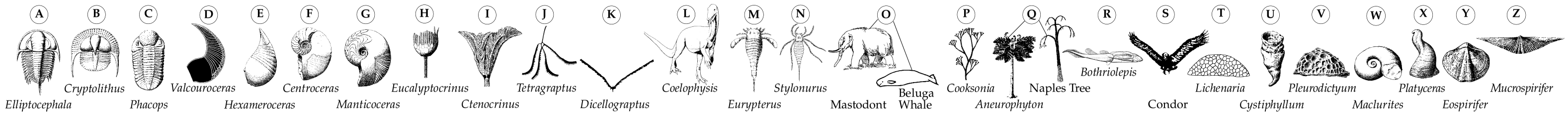

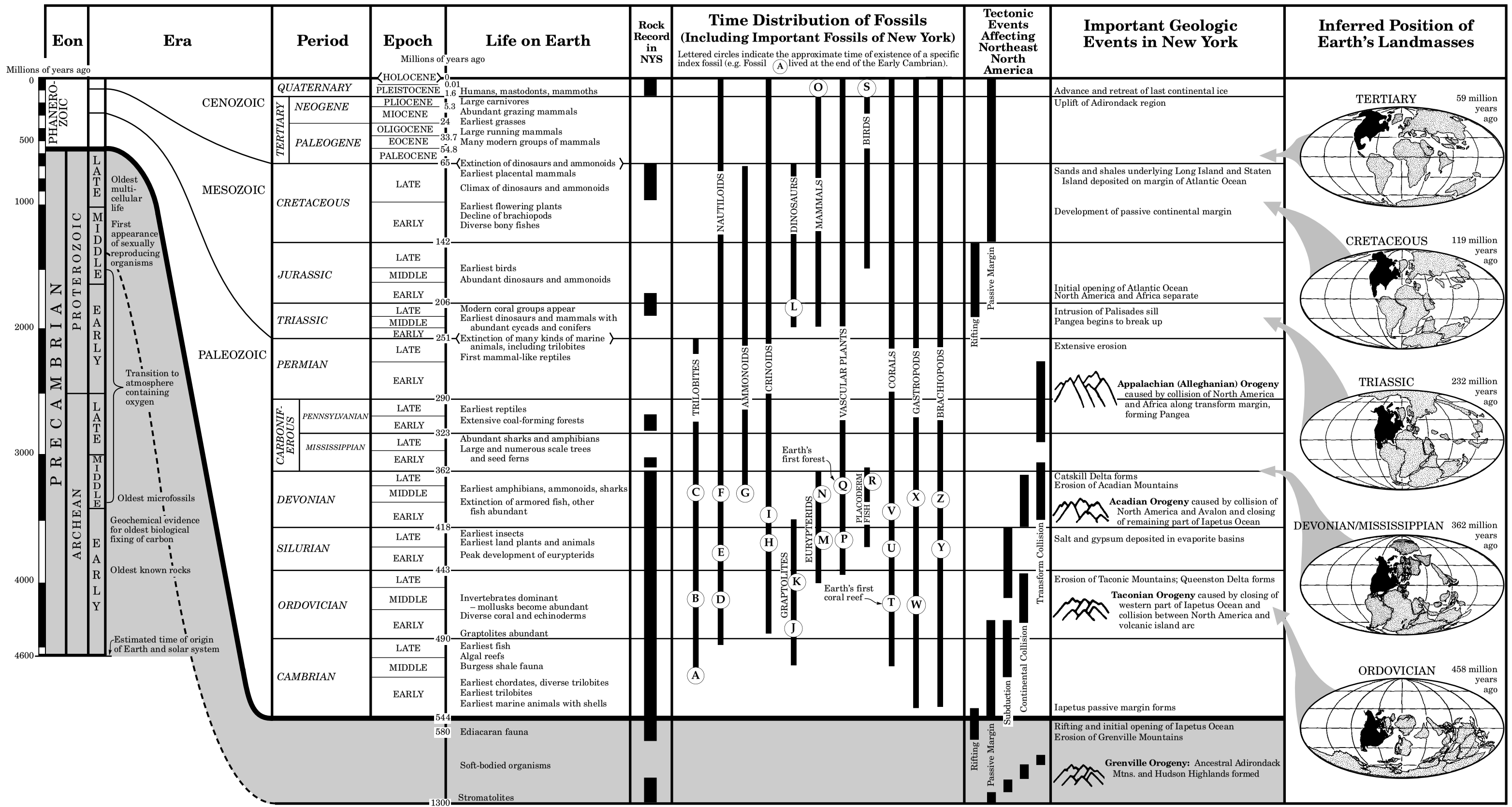

(Fossils not drawn to scale)

96-001TN (rev) 11/2006